Explaining X and Y with Proportionality

Name:

Determine what the value of A means in each problem.

1)

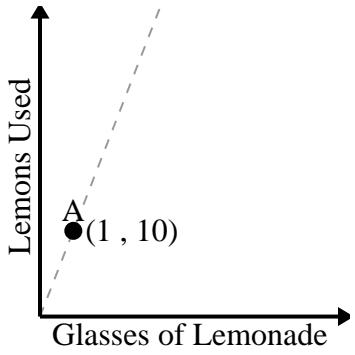

2)

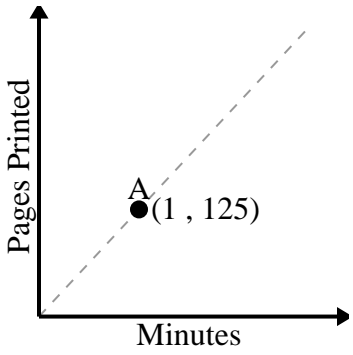

3)

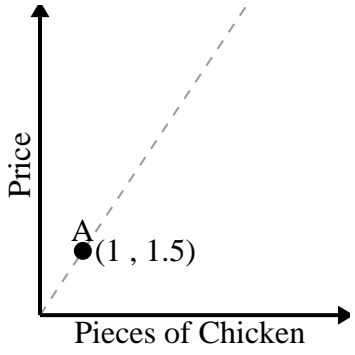

4)

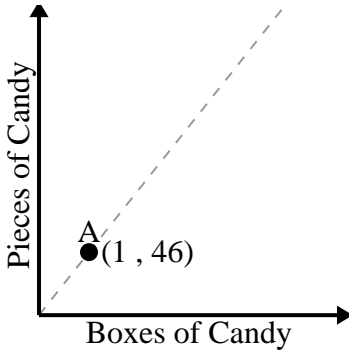

5)

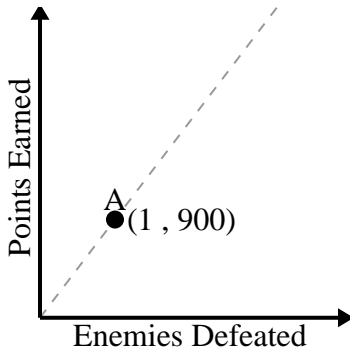

6)

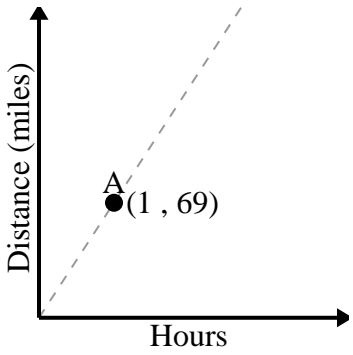

Determine what the value of A means in each problem.

1)

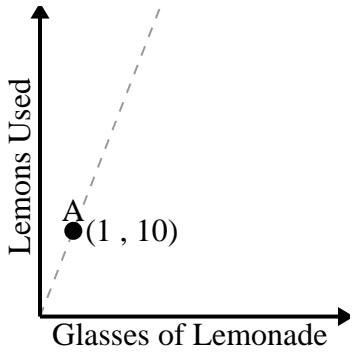

Every glass of lemonade requires 10 lemons.

2)

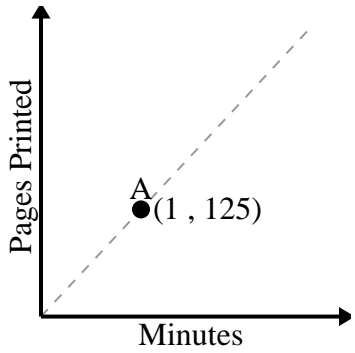

Every minute 125 pages are printed.

3)

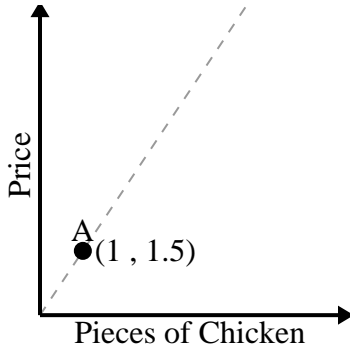

Every piece of chicken costs $1.5.

4)

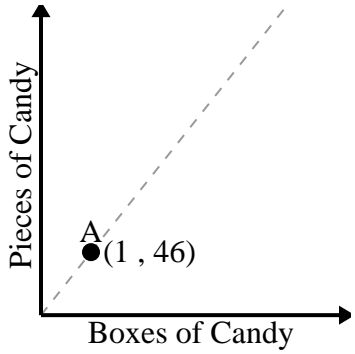

Every box of candy has 46 pieces of candy.

5)

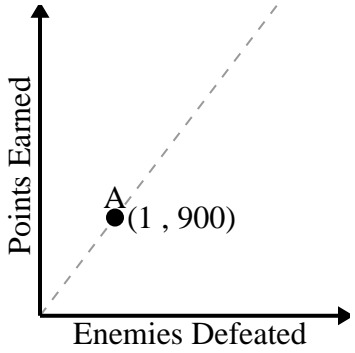

For every enemy defeated 900 points are earned.

6)

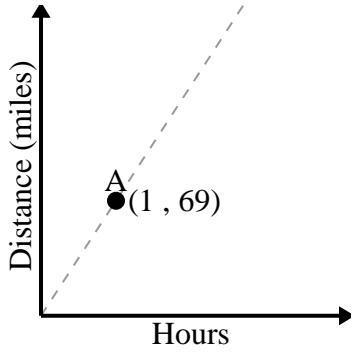

Every hour 69 miles are travelled.